Matching Equal Groups

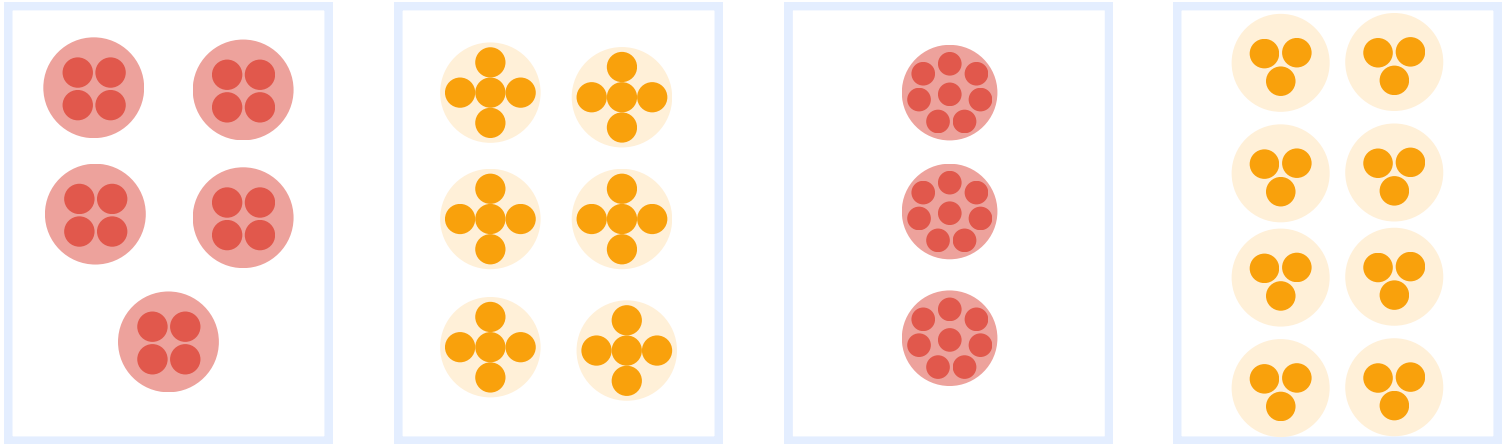

Drag and drop the multiplication or division problems below to match the equal groups models that it represents.

24÷8=3

6 x 5=30

20÷5=4

3 x 8=24

Matching Equal Groups

ANSWER KEY

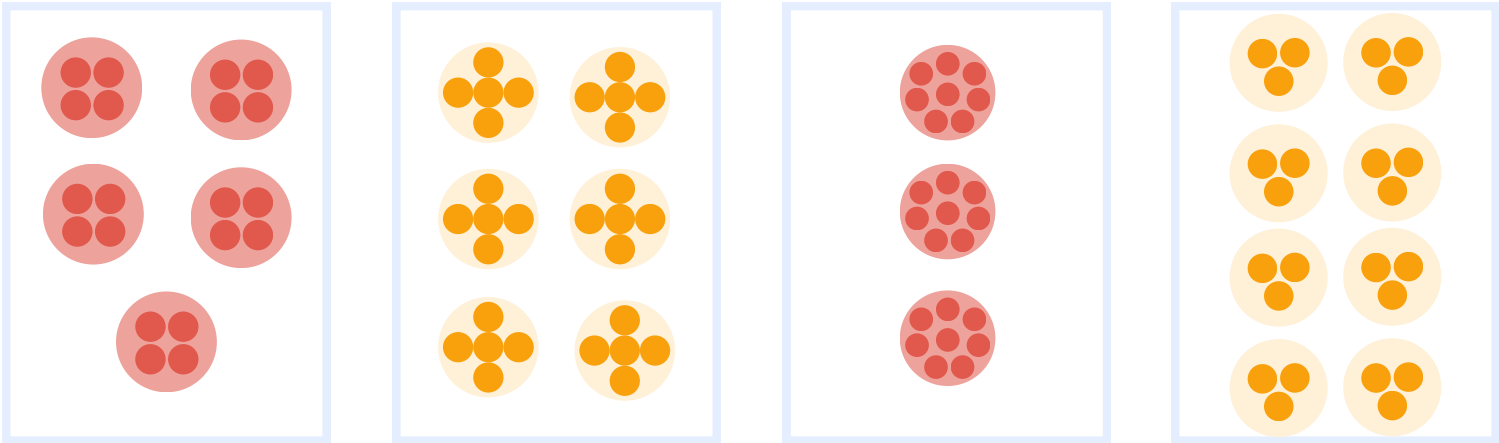

$20 \div 5 = 4$

$6 \times 5 = 30$

$3 \times 8 = 24$

$24 \div 8 = 3$